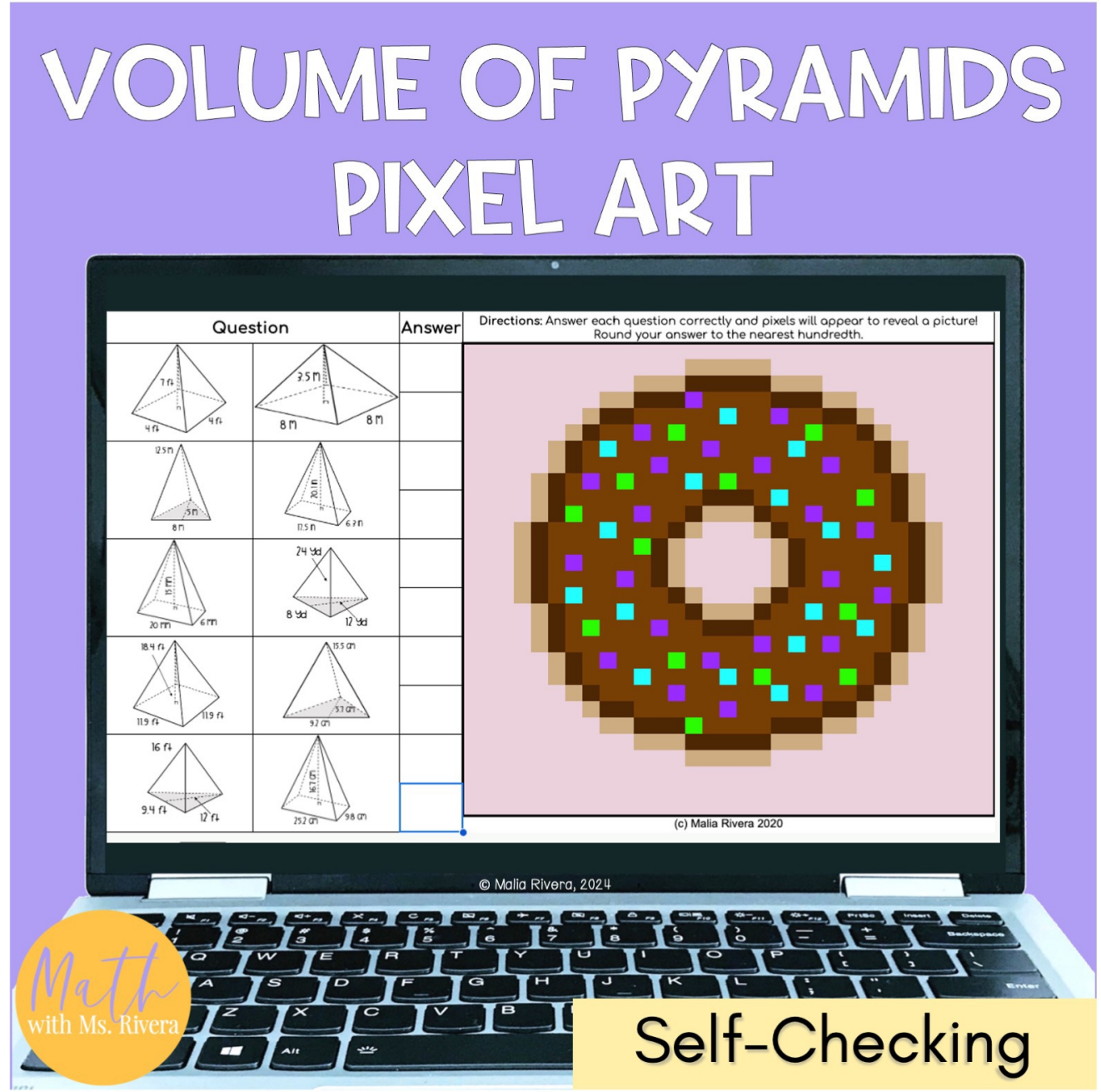

keep scrolling to get a sneak peek!

Help your 7th and 8th Grade students practice **calculating volume of pyramids**. Students are given both square and triangular-based pyramids.

Students will be eager to get the self-checking benefits from this digital pixel art activity!

© Malia Rivera, 2026

Volume of Pyramids Pixel Art

why do you need this?

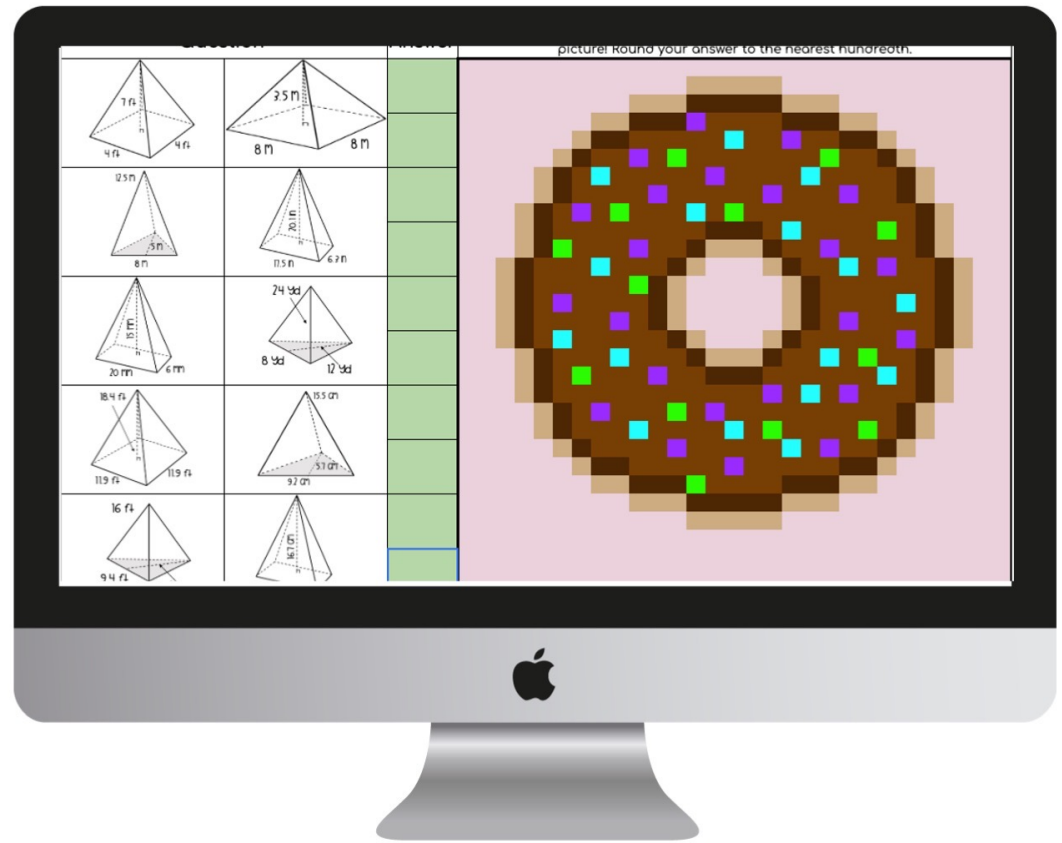

- It's self-checking! Your students will instantly know if they are correct or not.
- Help your students practice this essential math skill.
- Your students will be so engaged trying to figure out what the picture is!

© Malia Rivera, 2026

Volume of Pyramids Pixel Art *includes*:

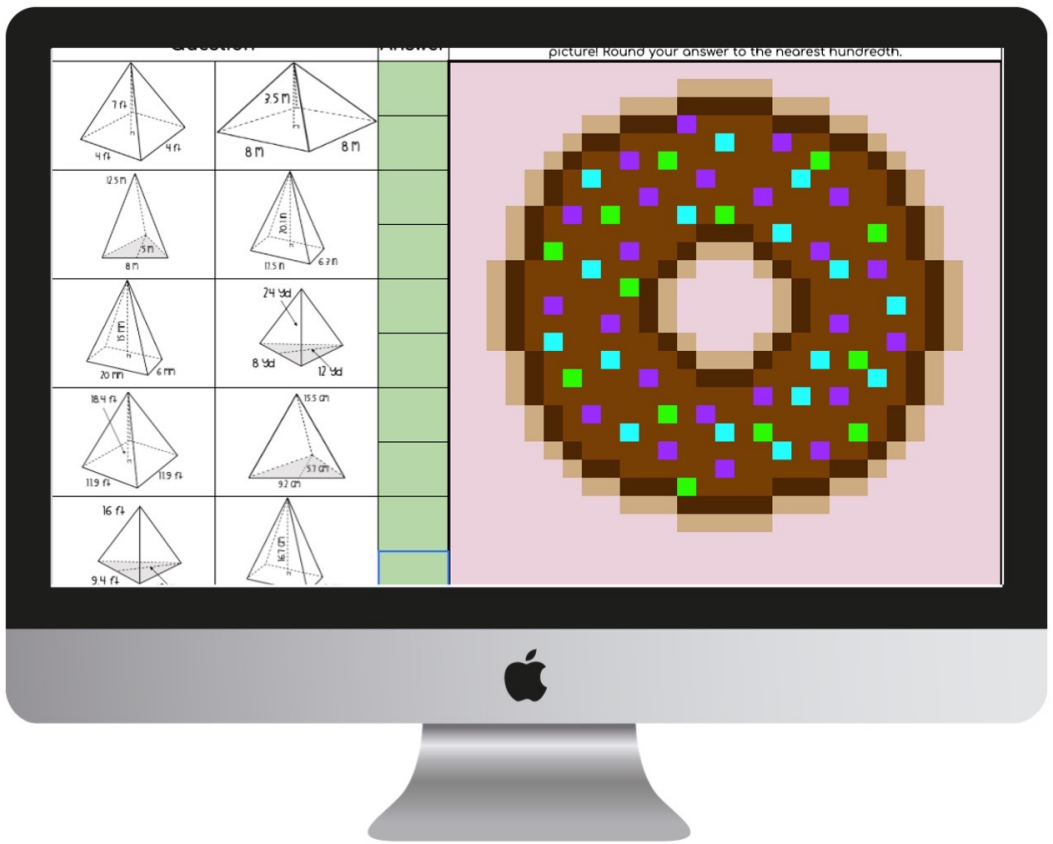

- ✅ 10 self-checking problems
- ✅ an answer key
- ✅ a self-checking version
- ✅ an assessment version

© Malia Rivera, 2026

Volume of Pyramids Pixel Art

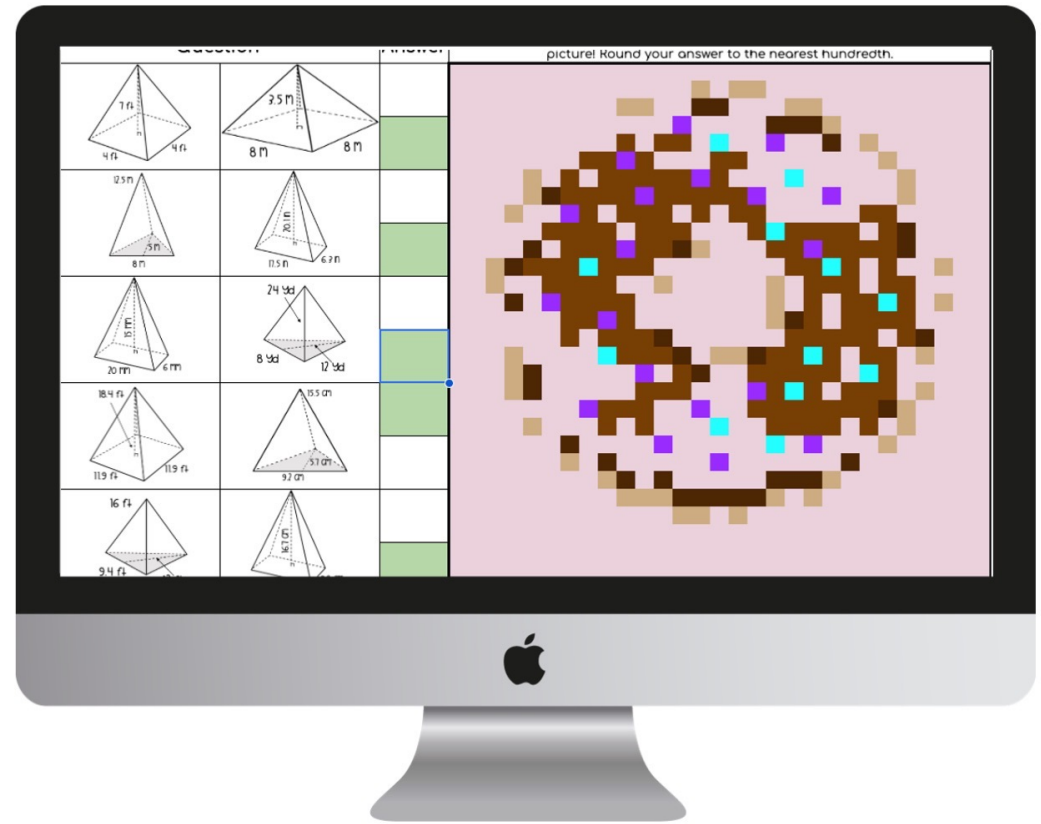

standards covered:

CCSS: 7.G.B.6

TEKs: 7.9.A

VA SOLs: MG.8.6.a

© Malia Rivera, 2026

Volume of Pyramids Pixel Art

Can be used with Google Sheets
and Microsoft Excel

Directions included!

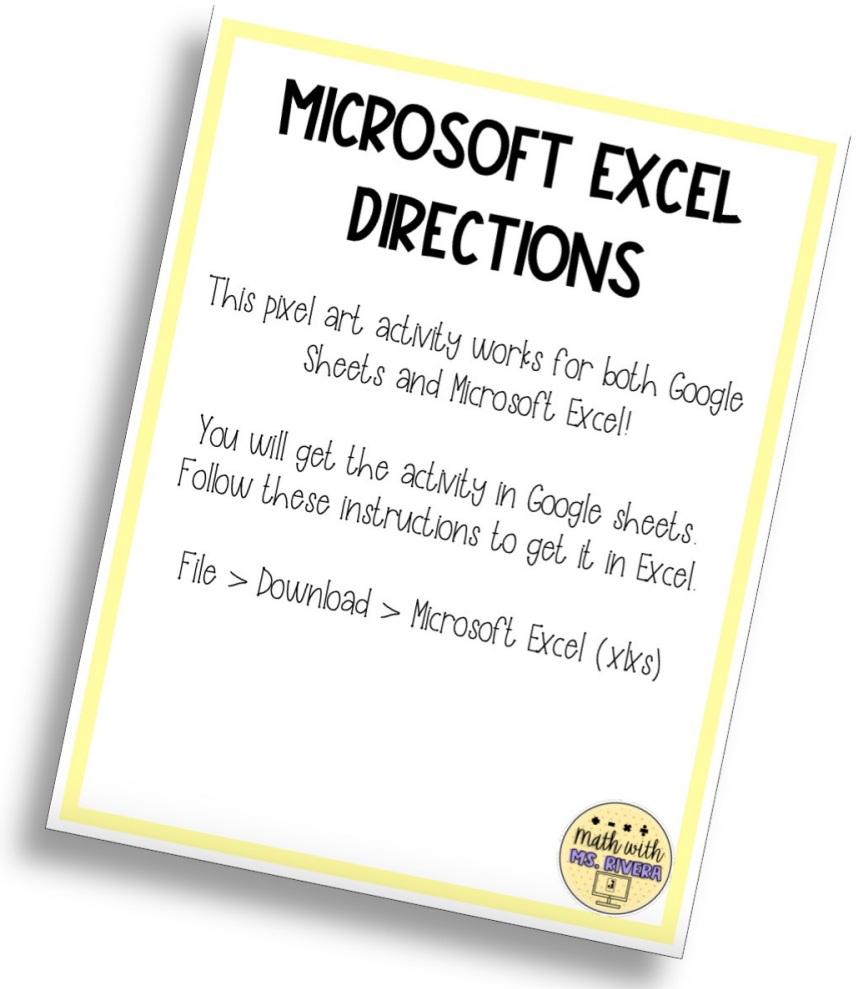
MICROSOFT EXCEL DIRECTIONS

This pixel art activity works for both Google Sheets and Microsoft Excel!

You will get the activity in Google sheets. Follow these instructions to get it in Excel.

File > Download > Microsoft Excel (xlxs)

math with MS. RIVERA

© Malia Rivera, 2026

How *pixel art* works

If they answer it correctly, some of the pixels will appear.

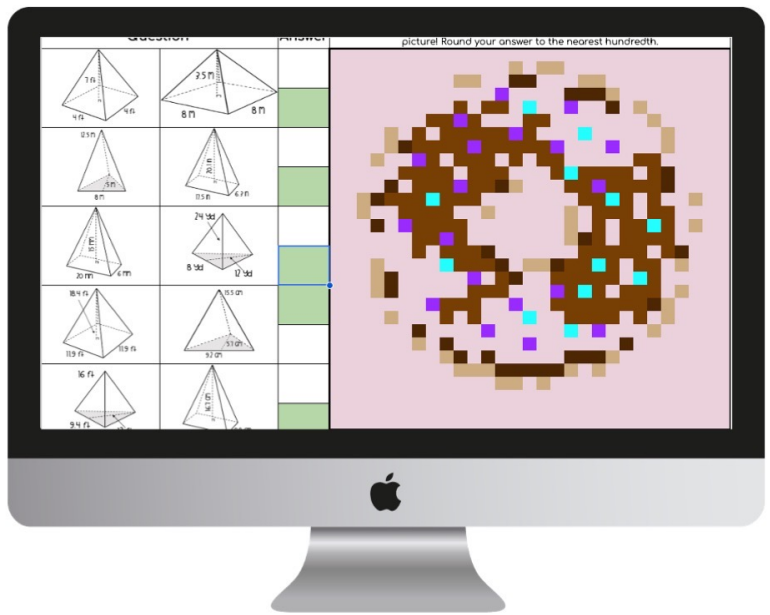

If they answer it incorrectly, the answer box will turn red & no pixels appear.

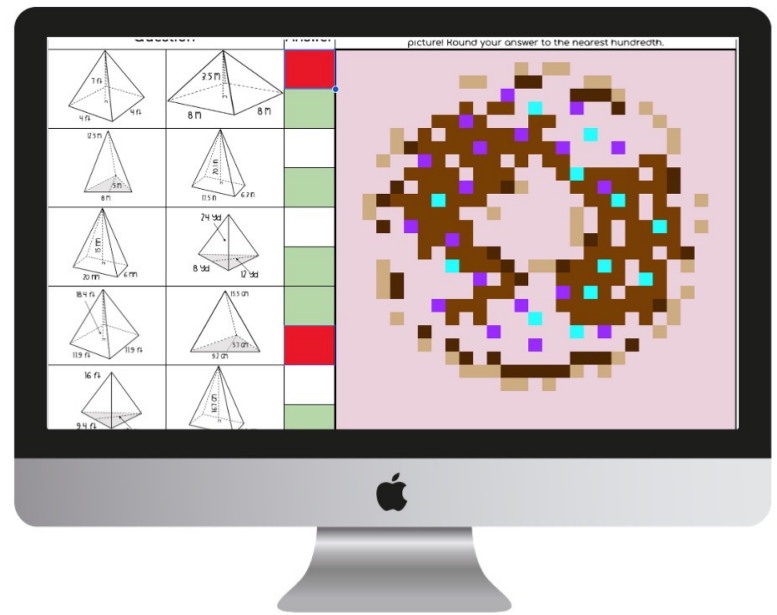

Your students will *love* tying to figure out what the picture is WHILE doing math!

© Malia Rivera, 2026

how to use this resource

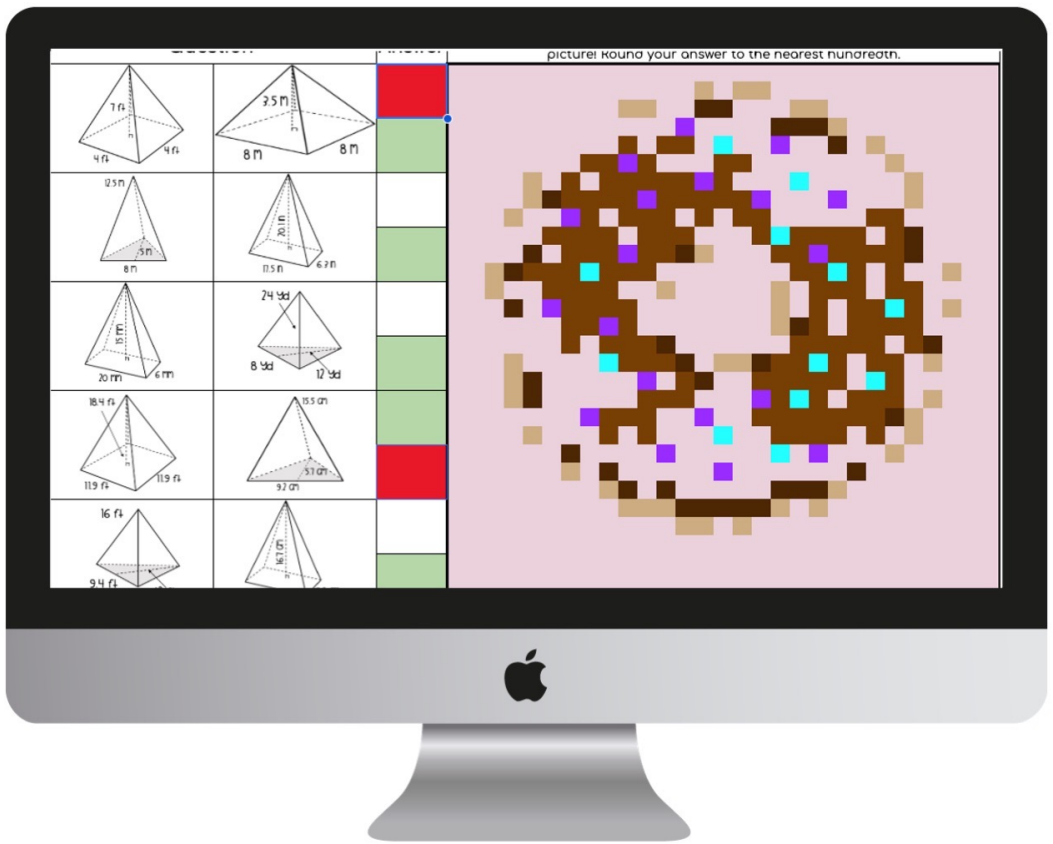

This is a great activity to use when reviewing how to calculate the volume of a pyramid given triangular & square-based pyramids.

It can be used right after teaching the concept or as homework.

This is also a **substitute-friendly** assignment!

© Malia Rivera, 2026

You may also *enjoy*...

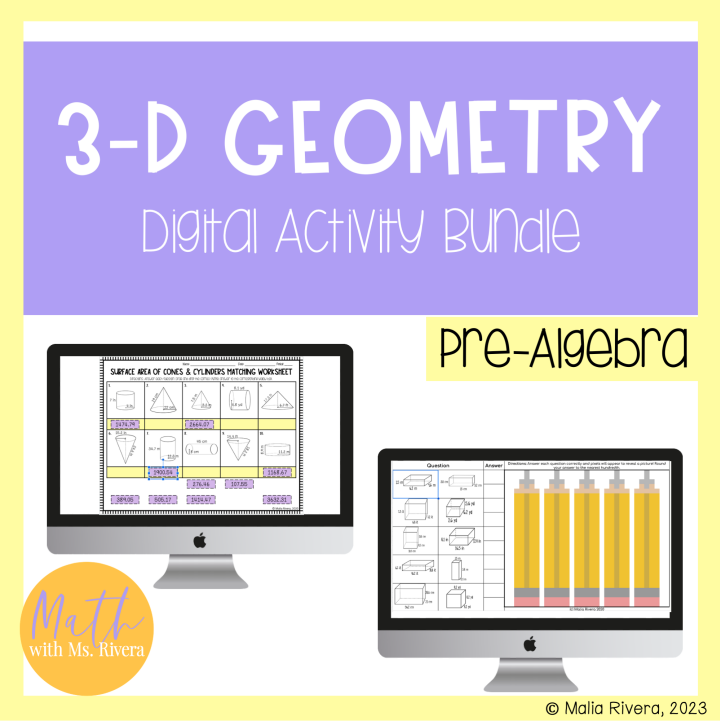

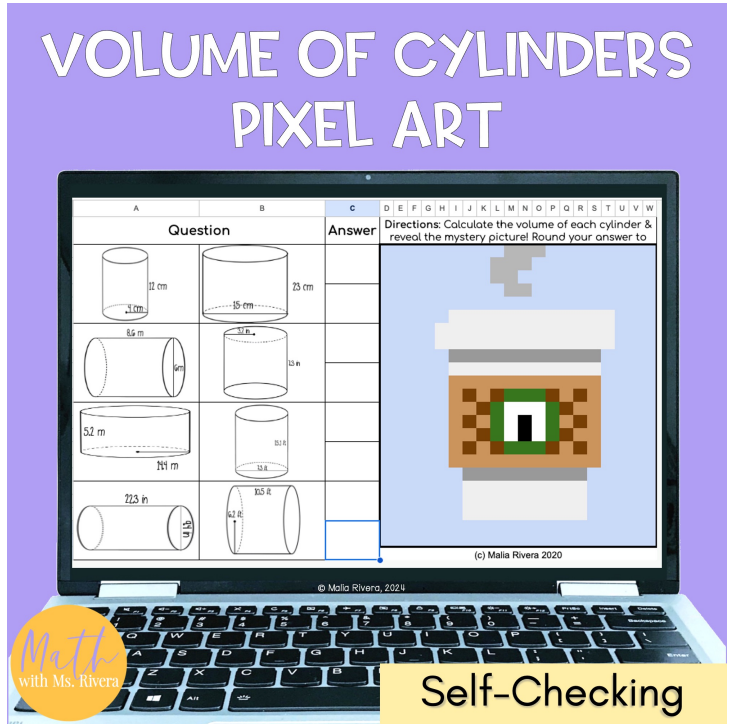

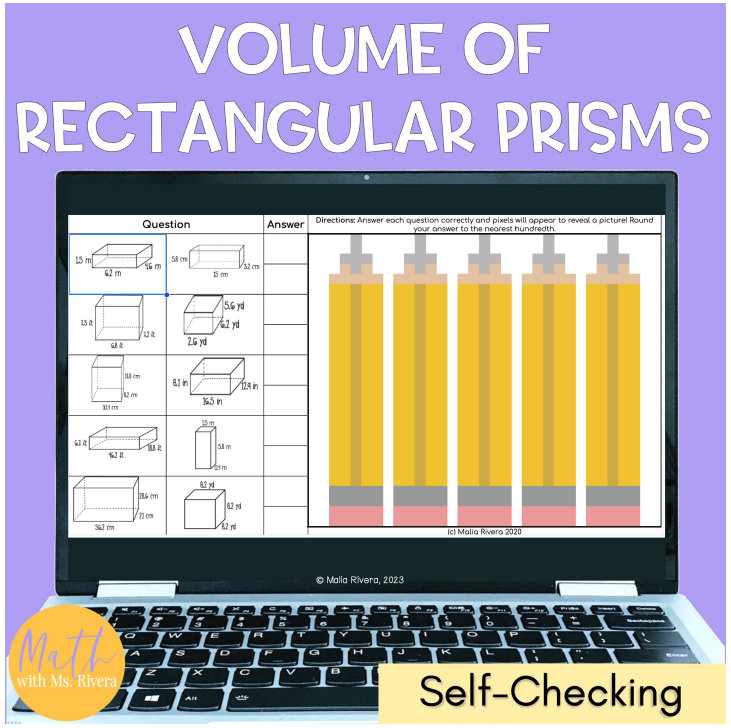

© Malia Rivera, 2026

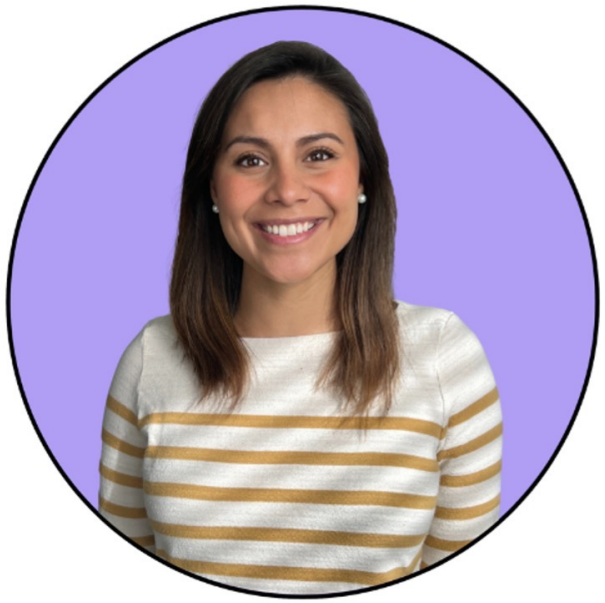

hey there!

My name is Malia and I'm passionate about making learning and practicing math fun. I love creating engaging math resources for my students and I hope your students enjoy this activity too!

Did you know you could get **FREE** money from TPT??

All you need to do is leave feedback on the product after you purchase. Click here to leave reviews and earn credits towards your next TPT purchase!

let's connect!

TPT

Follow my TPT store

Follow my Instagram

Email me

© Malia Rivera, 2026